Name _____

I Spy Symbols

Look at the glasses. Write the numbers and <, >, or =.

1. 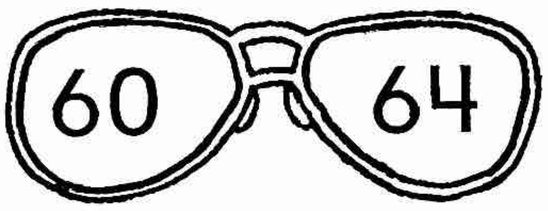

60 < 64

2. 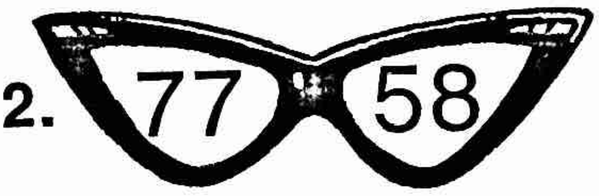

___ ○ ___

3. 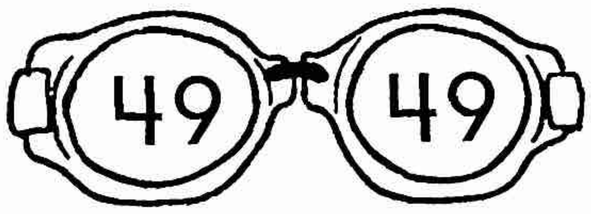

___ ○ ___

4. 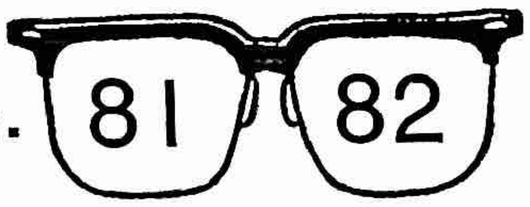

___ ○ ___

5. 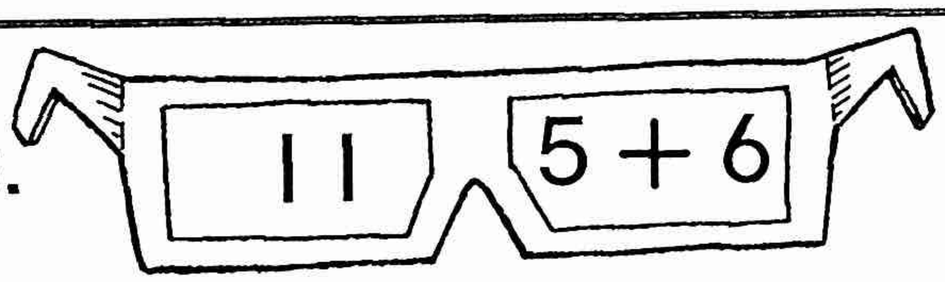

___ ○ ___

6. 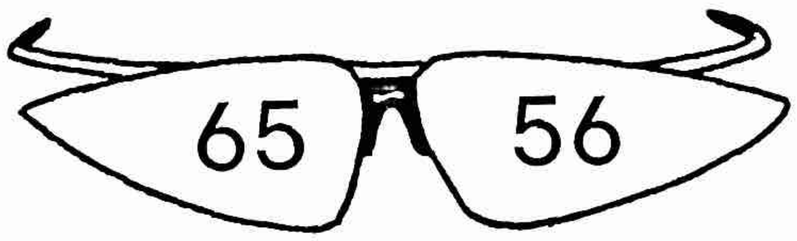

___ ○ ___

Write numbers to make each sentence true.

7. 88 < ___

8. ___ = 55

9. ___ > 75

10. ___ > 41

Math Journal Writing and Reasoning

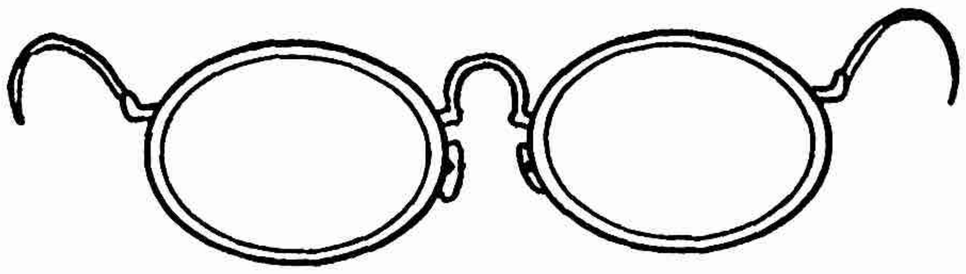

Write your own problem.

© Houghton Mifflin Harcourt Publishing Company